1. Ile jest razem kaczuszek? **2.** Policz koraliki. Dorysuj na drugiej nitce tyle koralików, aby razem było 13.
3. Pokoloruj tyle prostokątów, aby razem było 13.

13

Ile jest razem?

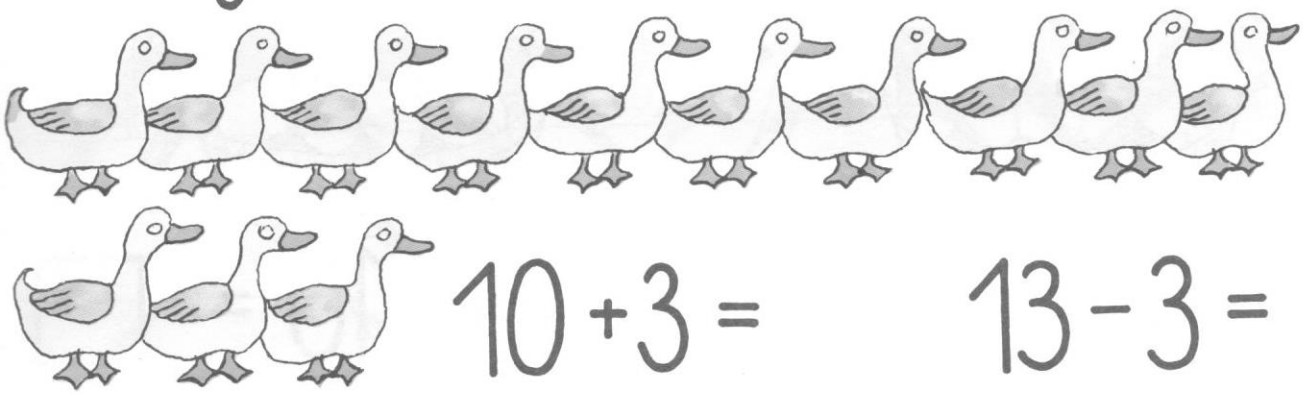

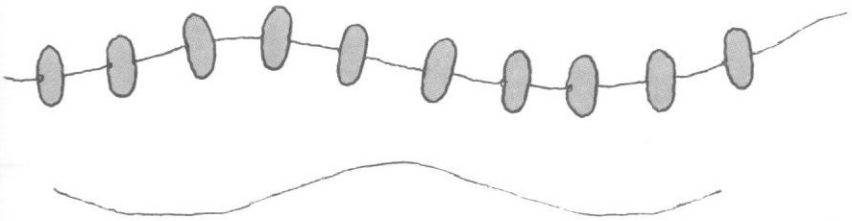

1

10 + 3 = 13 − 3 =

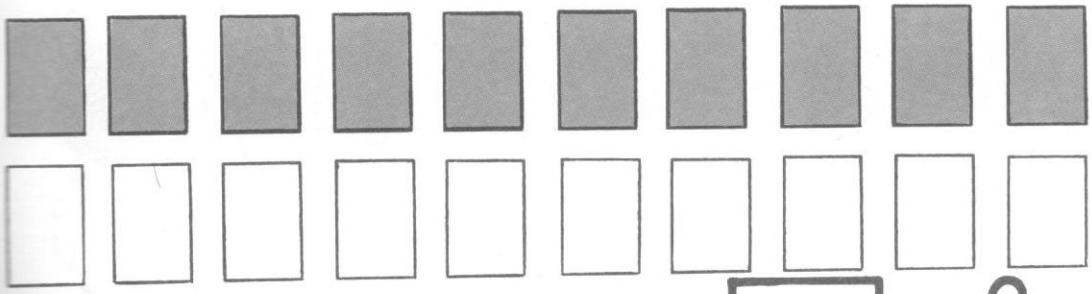

2

10 + □ = 13 13 − □ = 10

3

□ + 3 = 13