1. Ile to jest? **2.** Narysuj na drugiej nitce tyle koralików, aby razem było 11. **3.** Pokoloruj na czerwono tyle prostokątów, aby razem było 11.

11

Ile to jest?

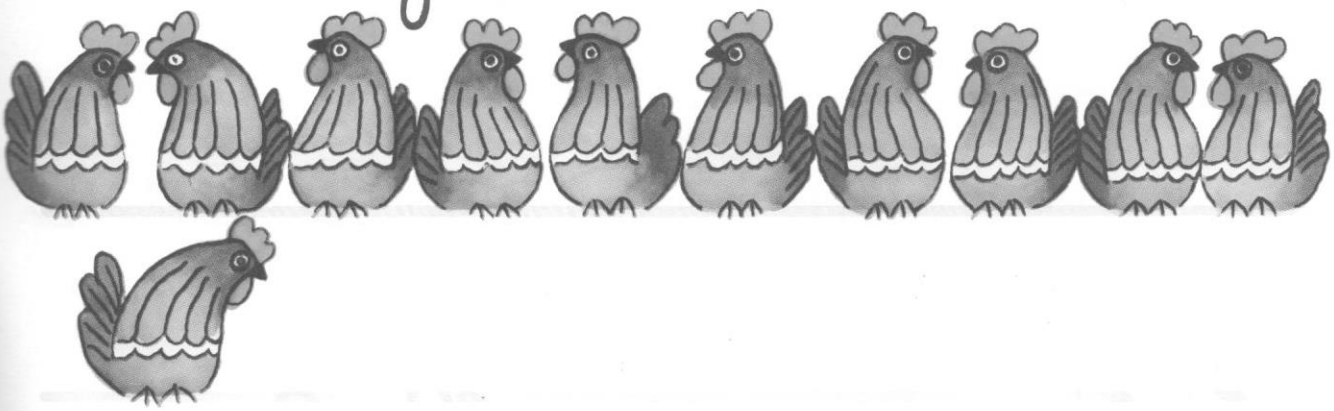

1

$10 + 1 = \square$ $\qquad$ $11 - 1 =$

2

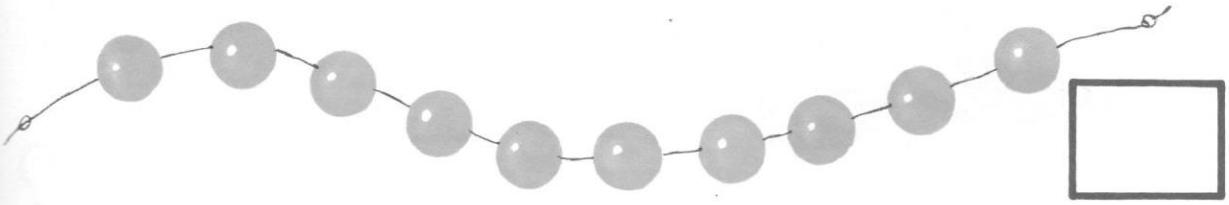

$10 + \square = 11$ $\qquad$ $11 - \square = 10$

3

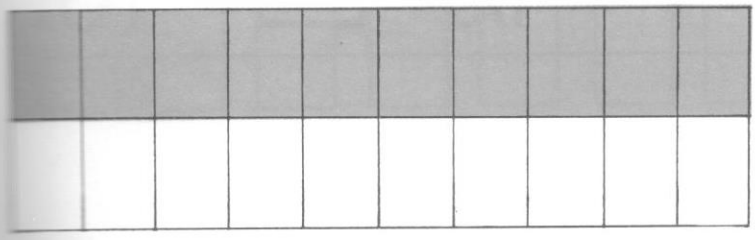

$\square + 1 = 11$