12

1, 2. Ile tu jest? Policz bociany (szpaki). **3.** Dorysuj tyle kwiatków, aby razem było 12.

Ile tu jest?

1

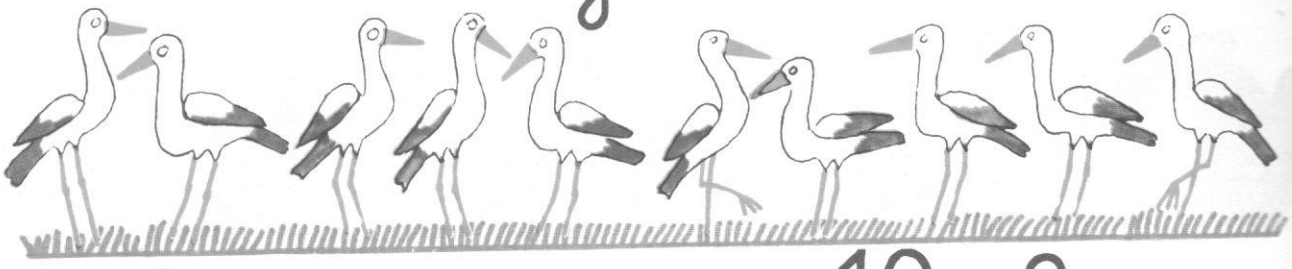

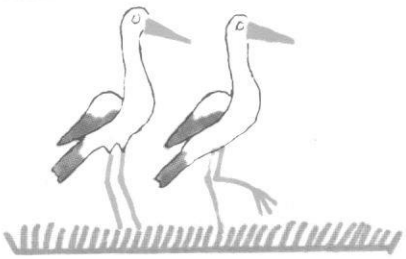

10 + 2 =

12 − 2 =

2

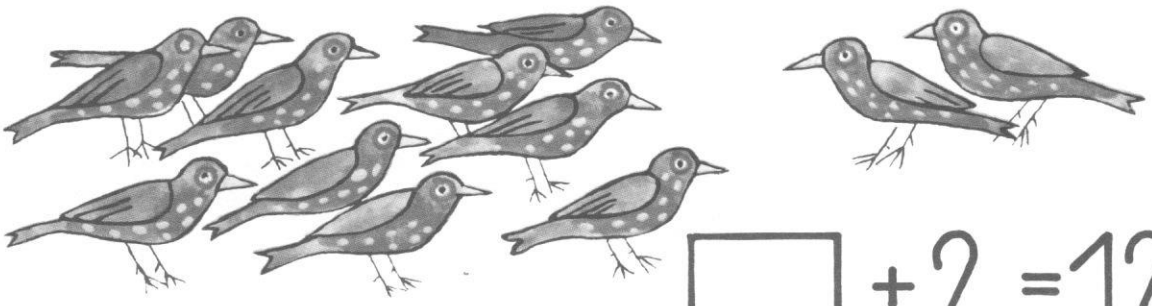

□ + 2 = 12

3

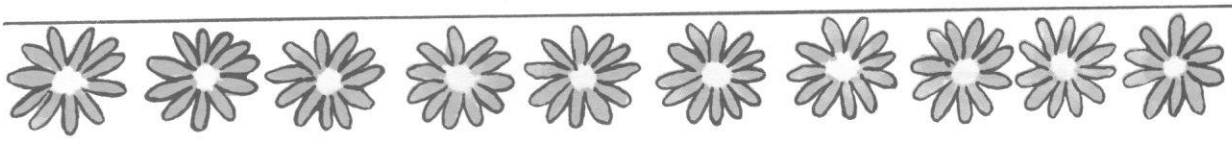

10 + □ = 12 12 − □ = 10